Cambridge Assessment International Education

# Cambridge IGCSE™

**PHYSICAL SCIENCE** **0652/11**

Paper 1 Multiple Choice (Core) **October/November 2020**

**45 minutes**

You must answer on the multiple choice answer sheet.

You will need: Multiple choice answer sheet
Soft clean eraser
Soft pencil (type B or HB is recommended)

**INSTRUCTIONS**

- There are **forty** questions on this paper. Answer **all** questions.
- For each question there are four possible answers **A**, **B**, **C** and **D**. Choose the **one** you consider correct and record your choice in soft pencil on the multiple choice answer sheet.
- Follow the instructions on the multiple choice answer sheet.
- Write in soft pencil.
- Write your name, centre number and candidate number on the multiple choice answer sheet in the spaces provided unless this has been done for you.
- Do **not** use correction fluid.
- Do **not** write on any bar codes.
- You may use a calculator.

**INFORMATION**

- The total mark for this paper is 40.
- Each correct answer will score one mark. A mark will not be deducted for a wrong answer.
- Any rough working should be done on this question paper.
- The Periodic Table is printed in the question paper.

This document has **16** pages. Blank pages are indicated.

IB20 11_0652_11/2RP
© UCLES 2020

**[Turn over**

https://xtremepape.rs/

**1**

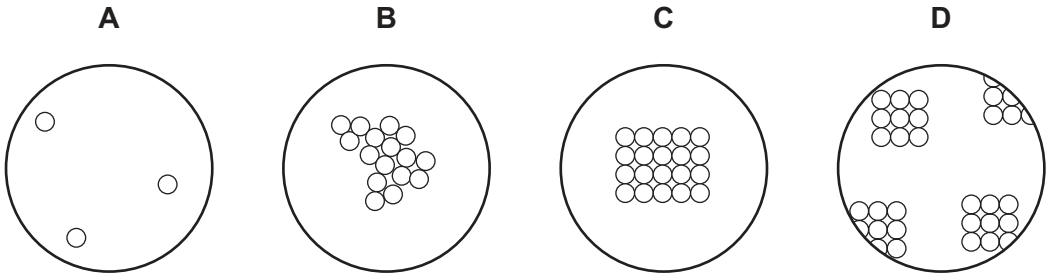

Which diagram represents the arrangement of particles in a liquid?

**2** A bottle of a solid is labelled as shown.

CITRIC ACID
(anhydrous)

melting point: 153 °C

The melting point of a sample from the bottle is measured.

The sample melts over a temperature range from 140 °C to 150 °C.

Which statement explains this observation?

**A** The sample contains a mixture of citric acid and other solids.

**B** The sample is too large.

**C** The sample has a pH less than 7.

**D** The sample is too small.

**3** Which statement describes a compound?

**A** It is a mixture of two or more elements.

**B** It is a substance containing two or more elements chemically combined.

**C** It is a substance that can be easily separated by physical means.

**D** It is a substance that cannot be broken down by chemical means.

**4** The element *moscovium* was first made in 2003.

An atom of the element moscovium is represented by the symbol $^{287}_{115}Mc$.

What is the total number of protons and neutrons in the nucleus of this atom?

**A** 115 **B** 172 **C** 287 **D** 402



https://xtremepape.rs/

**5** Rubidium iodide is an ionic compound.

Which row describes what happens to the rubidium and iodine atoms when they form ions?

| | rubidium atoms | iodine atoms |
|---|---|---|
| **A** | gain one electron | gain one electron |
| **B** | gain one electron | lose one electron |
| **C** | lose one electron | gain one electron |
| **D** | lose one electron | lose one electron |

**6** Which row describes the properties of an ionic compound?

| | volatility | solubility in water |
|---|---|---|
| **A** | low | insoluble |
| **B** | low | soluble |
| **C** | high | insoluble |
| **D** | high | soluble |

**7** Which statement about the structures of diamond and graphite is correct?

**A** They are both macromolecules.

**B** They both have a layered structure.

**C** They both have delocalised electrons.

**D** They both have each carbon atom joined to four others.

**8** The formula of aluminium sulfate is $Al_2(SO_4)_3$.

Which row shows the number of atoms of each element in aluminium sulfate?

| | Al | S | O |
|---|---|---|---|
| **A** | 2 | 1 | 4 |
| **B** | 2 | 1 | 12 |
| **C** | 2 | 3 | 4 |
| **D** | 2 | 3 | 12 |



https://xtremepape.rs/

**9** Magnesium reacts with acids to produce hydrogen gas.

Under which set of conditions is hydrogen produced most slowly?

| | magnesium | acid | temperature / °C |
|---|---|---|---|
| **A** | ribbon | concentrated | 40 |
| **B** | ribbon | dilute | 20 |
| **C** | powder | concentrated | 40 |
| **D** | powder | dilute | 20 |

**10** Word equations for two reactions are shown.

zinc oxide + carbon → zinc + carbon monoxide

iron + copper oxide → copper + iron oxide

Which statement about the two reactions is correct?

**A** Carbon and copper oxide have been oxidised.

**B** Carbon and iron have been reduced.

**C** Zinc oxide and copper oxide have been oxidised.

**D** Zinc oxide and copper oxide have been reduced.

**11** Wasp stings contain an alkali.

The pH values of some substances are shown.

| substance | pH value |
|---|---|
| saliva | 7.4 |
| lime | 12.4 |
| salt solution | 7.0 |
| vinegar | 3.5 |

Which substance could be used to neutralise a wasp sting?

**A** lime

**B** saliva

**C** salt solution

**D** vinegar



https://xtremepape.rs/

**12** A colourless solution of X is tested with aqueous sodium hydroxide and with acidified silver nitrate solution.

The results are shown.

| test | result |
|---|---|
| aqueous sodium hydroxide | white precipitate |
| acidified silver nitrate | white precipitate |

What is X?

**A** iron(II) carbonate

**B** iron(II) sulfate

**C** zinc sulfate

**D** zinc chloride

**13** What is used to show the presence of chlorine?

**A** a lighted splint

**B** bromine water

**C** damp litmus paper

**D** limewater

**14**

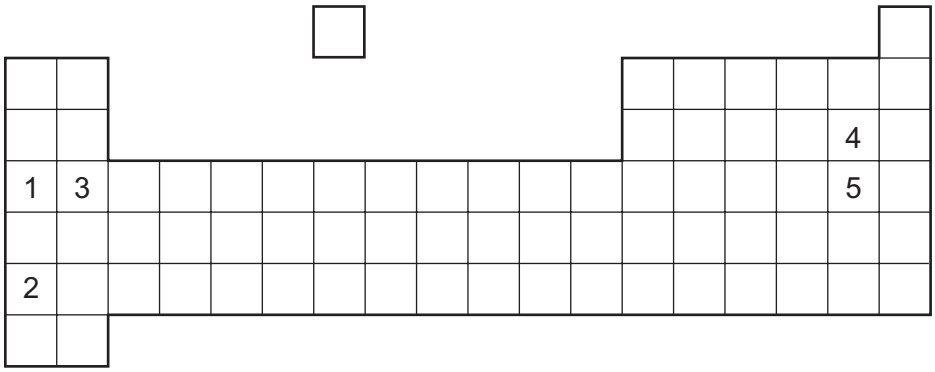

Part of the Periodic Table is shown.

Which pair of elements combine together to form an ionic compound?

**A** 1 and 2 **B** 2 and 3 **C** 3 and 4 **D** 4 and 5



https://xtremepape.rs/

**15** Some properties of aluminium are listed.

1 low density

2 good conductor of electricity

3 strong

4 shiny

One use of aluminium is in aircraft parts.

Which properties of aluminium are needed for this use?

**A** 1 and 2 **B** 1 and 3 **C** 2 and 3 **D** 2 and 4

**16** Which row shows a correct order of reactivity of metals?

| | least reactive | → | most reactive |
|---|---|---|---|
| **A** | copper | calcium | magnesium |
| **B** | copper | magnesium | calcium |
| **C** | iron | magnesium | zinc |
| **D** | zinc | iron | calcium |

**17** Which of the statements about water are correct?

1 Water is used as a solvent.

2 Water is used to prevent iron from rusting.

3 Water is a compound that contains two parts of oxygen to one part of hydrogen.

**A** 1 only **B** 2 only **C** 1 and 3 **D** 2 and 3

**18** One member of the alkane homologous series is butane which is used as a fuel.

What are the products of combustion when butane is burned in excess air?

**A** carbon and water

**B** carbon dioxide and hydrogen

**C** carbon dioxide and water

**D** carbon monoxide and water



https://xtremepape.rs/

**19**

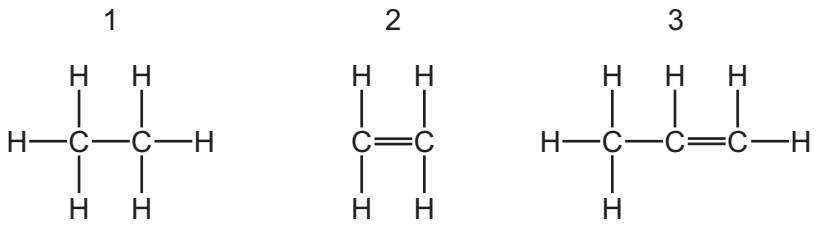

The structures of three hydrocarbons are shown.

Which hydrocarbons decolourise bromine water?

**A** 1 only **B** 2 only **C** 1 and 2 **D** 2 and 3

**20** Liquid X has the properties shown.

- It is colourless.
- It is flammable.
- It can be made by the reaction of ethene with steam.
- The complete combustion of X produces carbon dioxide and water.

What is X?

**A** ethanol

**B** methane

**C** petrol

**D** poly(ethene)

**21**

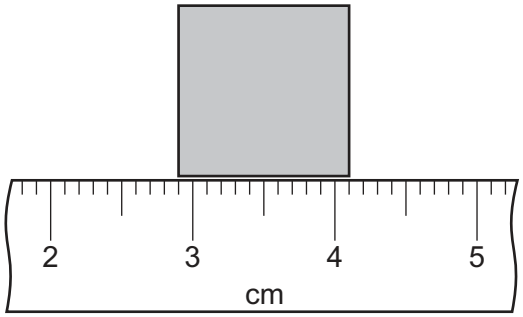

A metre rule is used to measure a side of a square.

What is the length of the side of the square?

**A** 1.0 cm **B** 1.2 cm **C** 2.9 cm **D** 4.1 cm



https://xtremepape.rs/

**22** What does the gradient of a speed–time graph show?

**A** acceleration

**B** average speed

**C** final speed

**D** distance travelled

**23**

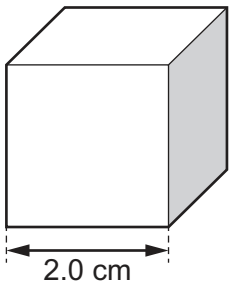

The diagram shows a solid cube of metal. Each side has a length of 2.0 cm. The mass of the cube is 72 g.

What is the density of the metal?

**A** $9.0\,g/cm^3$ **B** $18\,g/cm^3$ **C** $288\,g/cm^3$ **D** $576\,g/cm^3$

**24**

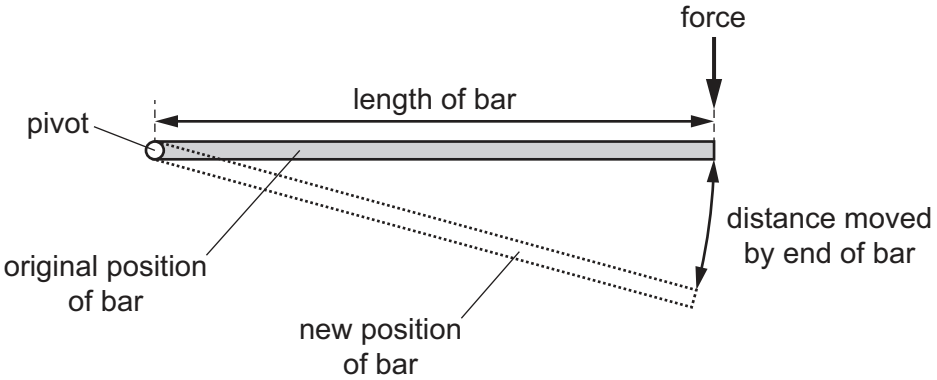

A bar has a pivot at one end. A force acts on the other end of the bar and makes the bar rotate about the pivot.

Which equation shows how the moment of the force is calculated?

**A** $\text{moment} = \dfrac{\text{force}}{\text{distance moved by end of bar}}$

**B** $\text{moment} = \dfrac{\text{force}}{\text{length of bar}}$

**C** moment = force × distance moved by end of bar

**D** moment = force × length of bar



https://xtremepape.rs/

**25**

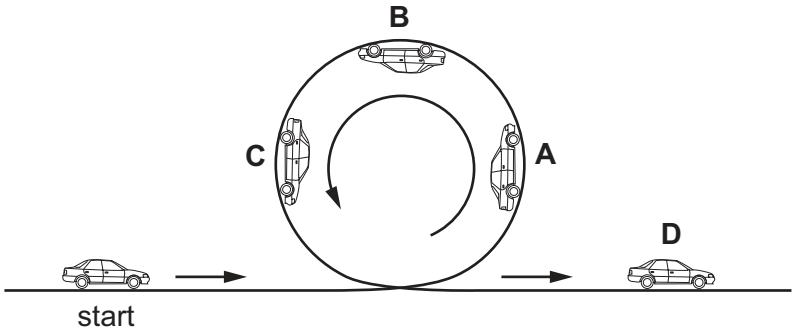

A toy car without a motor is pushed, then follows the looped track shown.

At which labelled point on the track is the kinetic energy (energy of motion) of the car decreasing and the potential energy (energy of position) increasing?

**26** A student measures his power output by lifting a load of weight *W* through a vertical height *h*. In time *t*, he lifts the load *n* times.

The student changes one of these variables to increase his power output.

Which change produces this increase?

**A** decreasing *h*

**B** decreasing *n*

**C** decreasing *t*

**D** decreasing *W*

**27**

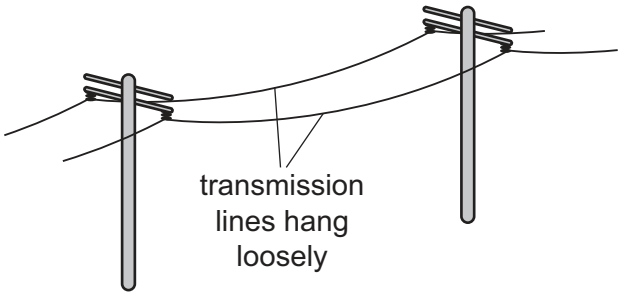

When electricity transmission lines are suspended from poles, they are allowed to hang loosely instead of being tightly stretched.

The diagram shows the arrangement.

Why are the transmission lines allowed to hang loosely?

**A** It prevents them from breaking when the temperature decreases.

**B** It prevents them from breaking when the temperature increases.

**C** It prevents them from touching the ground when the temperature decreases.

**D** It prevents them from touching the ground when the temperature increases.



https://xtremepape.rs/

**28** Which row shows what happens to the temperature of a solid as it melts, and to the temperature of a liquid as it boils?

| | temperature of a solid as it melts | temperature of a liquid as it boils |
|---|---|---|
| **A** | increases | increases |
| **B** | no change | increases |
| **C** | increases | no change |
| **D** | no change | no change |

**29**

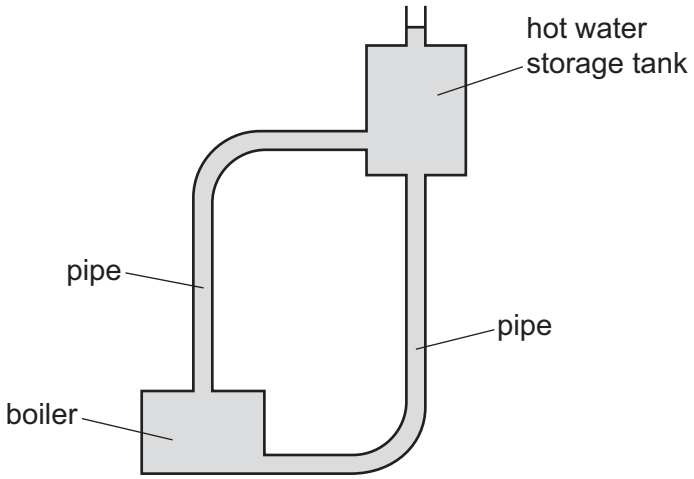

The diagram shows part of the hot water system in a house.

Water is heated in the boiler and moves, without using a pump, up to the hot water storage tank.

By which process does the heated water move up from the boiler to the hot water storage tank?

**A** conduction

**B** convection

**C** emission

**D** radiation

**30** A boy throws a small stone into a pond. A wave spreads out from where the stone hits the water.

The boy notices that 8 wave crests reach the side of the pond every 5.0 s.

What is the frequency of the wave?

**A** 0.20 Hz **B** 0.63 Hz **C** 1.6 Hz **D** 40 Hz



https://xtremepape.rs/

**31**

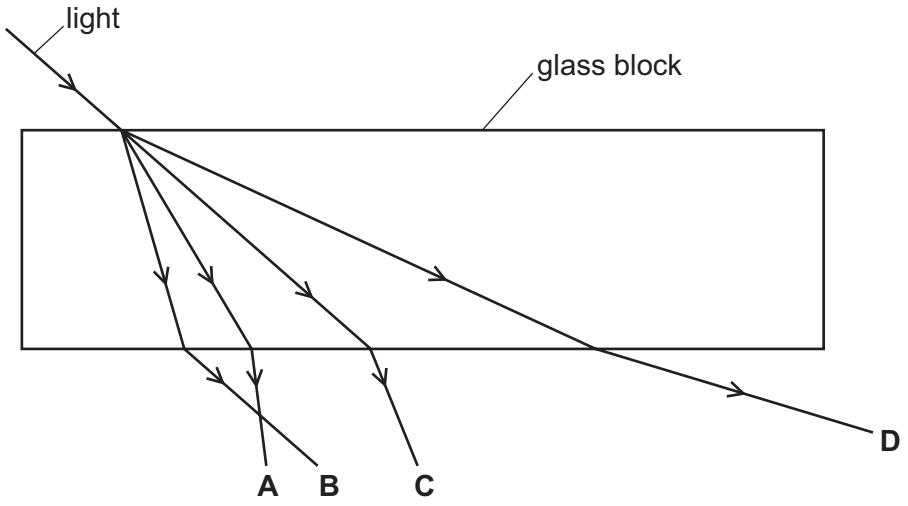

The diagram shows light incident on a glass block.

Which labelled arrow shows the path of the light passing through and after it has passed through the block?

**32** What is the approximate range of frequencies of sound that can be heard by the human ear?

**A** 2 Hz to 2000 Hz

**B** 2 kHz to 2000 kHz

**C** 20 Hz to 20 000 Hz

**D** 20 kHz to 20 000 kHz

**33** An electric door lock contains a permanent magnet and an electromagnet.

What are suitable materials for the permanent magnet and for the core of the electromagnet?

| | permanent magnet | core of electromagnet |
|---|---|---|
| **A** | soft iron | soft iron |
| **B** | soft iron | steel |
| **C** | steel | soft iron |
| **D** | steel | steel |



https://xtremepape.rs/

**34** Two plastic rods are each rubbed with a cloth.

The rods are brought close to each other and they move apart.

Which statement explains this?

**A** Like charges repel.

**B** Like poles repel.

**C** Unlike charges repel.

**D** Unlike poles repel.

**35**

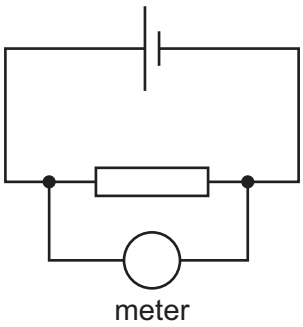

A meter is connected across a resistor as shown.

Which row gives the quantity measured by the meter and the unit?

| | quantity | unit |
|---|---|---|
| **A** | current | ampere |
| **B** | current | volt |
| **C** | potential difference | ampere |
| **D** | potential difference | volt |

**36** How does the resistance of a wire change when its length increases and when its diameter decreases?

| | length increases | diameter decreases |
|---|---|---|
| **A** | resistance decreases | resistance decreases |
| **B** | resistance decreases | resistance increases |
| **C** | resistance increases | resistance decreases |
| **D** | resistance increases | resistance increases |



https://xtremepape.rs/

**37** Four 240 V lamps are to be powered by a 240 V supply.

Which circuit allows all four lamps to light at full brightness?

**A**

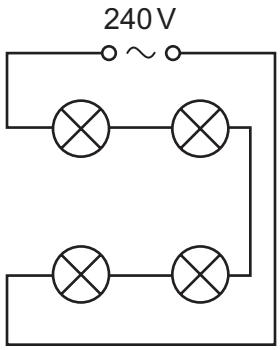


**B**

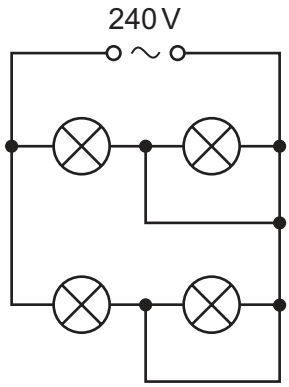


**C**

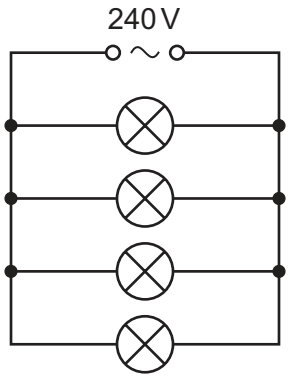


**D**

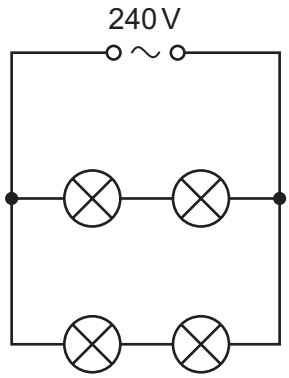


**38** Overheating of a cable in an electric circuit is a safety hazard.

How can overheating of the cable be prevented?

**A** Do not switch off the circuit with damp hands.

**B** Make sure that the current does not become too large.

**C** Use thicker insulation on the cable.

**D** Use a thinner cable.



https://xtremepape.rs/

**39**

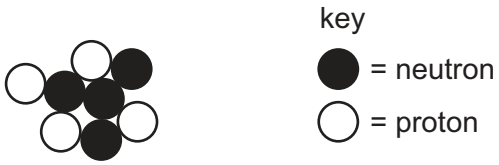

The diagram represents the nucleus of an atom.

Which diagram represents the nucleus of a different isotope of this atom?

**A**

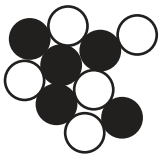

**B**

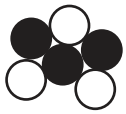

**C**

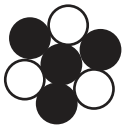

**D**

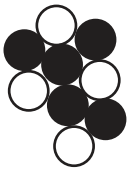

**40** A scientist measures the radiation emitted from a radioactive material every week for three weeks.

The results are shown but the reading for week 1 is missing.

| time / weeks | number of emissions per minute |
|---|---|
| 0 | 2000 |
| 1 | missing reading |
| 2 | 500 |
| 3 | 250 |

What is the most likely reading for week 1?

**A** 750 emissions per minute

**B** 1000 emissions per minute

**C** 1500 emissions per minute

**D** 1750 emissions per minute



https://xtremepape.rs/

**BLANK PAGE**

Permission to reproduce items where third-party owned material protected by copyright is included has been sought and cleared where possible. Every reasonable effort has been made by the publisher (UCLES) to trace copyright holders, but if any items requiring clearance have unwittingly been included, the publisher will be pleased to make amends at the earliest possible opportunity.

To avoid the issue of disclosure of answer-related information to candidates, all copyright acknowledgements are reproduced online in the Cambridge Assessment International Education Copyright Acknowledgements Booklet. This is produced for each series of examinations and is freely available to download at www.cambridgeinternational.org after the live examination series.

Cambridge Assessment International Education is part of the Cambridge Assessment Group. Cambridge Assessment is the brand name of the University of Cambridge Local Examinations Syndicate (UCLES), which itself is a department of the University of Cambridge.

© UCLES 2020 

https://xtremepape.rs/

## The Periodic Table of Elements

**Key**

| atomic number |
|---|
| **atomic symbol** |
| name |
| relative atomic mass |

| Group | I | II | | | | | | | | | | | III | IV | V | VI | VII | VIII |
|---|---|---|---|---|---|---|---|---|---|---|---|---|---|---|---|---|---|---|
| | | | | | | | | 1<br>H<br>hydrogen<br>1 | | | | | | | | | | 2<br>He<br>helium<br>4 |
| | 3<br>Li<br>lithium<br>7 | 4<br>Be<br>beryllium<br>9 | | | | | | | | | | | 5<br>B<br>boron<br>11 | 6<br>C<br>carbon<br>12 | 7<br>N<br>nitrogen<br>14 | 8<br>O<br>oxygen<br>16 | 9<br>F<br>fluorine<br>19 | 10<br>Ne<br>neon<br>20 |
| | 11<br>Na<br>sodium<br>23 | 12<br>Mg<br>magnesium<br>24 | | | | | | | | | | | 13<br>Al<br>aluminium<br>27 | 14<br>Si<br>silicon<br>28 | 15<br>P<br>phosphorus<br>31 | 16<br>S<br>sulfur<br>32 | 17<br>Cl<br>chlorine<br>35.5 | 18<br>Ar<br>argon<br>40 |
| | 19<br>K<br>potassium<br>39 | 20<br>Ca<br>calcium<br>40 | 21<br>Sc<br>scandium<br>45 | 22<br>Ti<br>titanium<br>48 | 23<br>V<br>vanadium<br>51 | 24<br>Cr<br>chromium<br>52 | 25<br>Mn<br>manganese<br>55 | 26<br>Fe<br>iron<br>56 | 27<br>Co<br>cobalt<br>59 | 28<br>Ni<br>nickel<br>59 | 29<br>Cu<br>copper<br>64 | 30<br>Zn<br>zinc<br>65 | 31<br>Ga<br>gallium<br>70 | 32<br>Ge<br>germanium<br>73 | 33<br>As<br>arsenic<br>75 | 34<br>Se<br>selenium<br>79 | 35<br>Br<br>bromine<br>80 | 36<br>Kr<br>krypton<br>84 |
| | 37<br>Rb<br>rubidium<br>85 | 38<br>Sr<br>strontium<br>88 | 39<br>Y<br>yttrium<br>89 | 40<br>Zr<br>zirconium<br>91 | 41<br>Nb<br>niobium<br>93 | 42<br>Mo<br>molybdenum<br>96 | 43<br>Tc<br>technetium<br>– | 44<br>Ru<br>ruthenium<br>101 | 45<br>Rh<br>rhodium<br>103 | 46<br>Pd<br>palladium<br>106 | 47<br>Ag<br>silver<br>108 | 48<br>Cd<br>cadmium<br>112 | 49<br>In<br>indium<br>115 | 50<br>Sn<br>tin<br>119 | 51<br>Sb<br>antimony<br>122 | 52<br>Te<br>tellurium<br>128 | 53<br>I<br>iodine<br>127 | 54<br>Xe<br>xenon<br>131 |
| | 55<br>Cs<br>caesium<br>133 | 56<br>Ba<br>barium<br>137 | 57–71<br>lanthanoids | 72<br>Hf<br>hafnium<br>178 | 73<br>Ta<br>tantalum<br>181 | 74<br>W<br>tungsten<br>184 | 75<br>Re<br>rhenium<br>186 | 76<br>Os<br>osmium<br>190 | 77<br>Ir<br>iridium<br>192 | 78<br>Pt<br>platinum<br>195 | 79<br>Au<br>gold<br>197 | 80<br>Hg<br>mercury<br>201 | 81<br>Tl<br>thallium<br>204 | 82<br>Pb<br>lead<br>207 | 83<br>Bi<br>bismuth<br>209 | 84<br>Po<br>polonium<br>– | 85<br>At<br>astatine<br>– | 86<br>Rn<br>radon<br>– |
| | 87<br>Fr<br>francium<br>– | 88<br>Ra<br>radium<br>– | 89–103<br>actinoids | 104<br>Rf<br>rutherfordium<br>– | 105<br>Db<br>dubnium<br>– | 106<br>Sg<br>seaborgium<br>– | 107<br>Bh<br>bohrium<br>– | 108<br>Hs<br>hassium<br>– | 109<br>Mt<br>meitnerium<br>– | 110<br>Ds<br>darmstadtium<br>– | 111<br>Rg<br>roentgenium<br>– | 112<br>Cn<br>copernicium<br>– | | 114<br>Fl<br>flerovium<br>– | | 116<br>Lv<br>livermorium<br>– | | |

| | | | | | | | | | | | | | | | |
|---|---|---|---|---|---|---|---|---|---|---|---|---|---|---|---|
| lanthanoids | 57<br>La<br>lanthanum<br>139 | 58<br>Ce<br>cerium<br>140 | 59<br>Pr<br>praseodymium<br>141 | 60<br>Nd<br>neodymium<br>144 | 61<br>Pm<br>promethium<br>– | 62<br>Sm<br>samarium<br>150 | 63<br>Eu<br>europium<br>152 | 64<br>Gd<br>gadolinium<br>157 | 65<br>Tb<br>terbium<br>159 | 66<br>Dy<br>dysprosium<br>163 | 67<br>Ho<br>holmium<br>165 | 68<br>Er<br>erbium<br>167 | 69<br>Tm<br>thulium<br>169 | 70<br>Yb<br>ytterbium<br>173 | 71<br>Lu<br>lutetium<br>175 |
| actinoids | 89<br>Ac<br>actinium<br>– | 90<br>Th<br>thorium<br>232 | 91<br>Pa<br>protactinium<br>231 | 92<br>U<br>uranium<br>238 | 93<br>Np<br>neptunium<br>– | 94<br>Pu<br>plutonium<br>– | 95<br>Am<br>americium<br>– | 96<br>Cm<br>curium<br>– | 97<br>Bk<br>berkelium<br>– | 98<br>Cf<br>californium<br>– | 99<br>Es<br>einsteinium<br>– | 100<br>Fm<br>fermium<br>– | 101<br>Md<br>mendelevium<br>– | 102<br>No<br>nobelium<br>– | 103<br>Lr<br>lawrencium<br>– |

The volume of one mole of any gas is 24 $dm^3$ at room temperature and pressure (r.t.p.).

© UCLES 2020

https://xtremepape.rs/